MS

Je m'appelle : .....

Mon niveau : .....

Prémaths

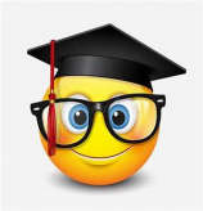

☞ ***Compte les points des dominos :***

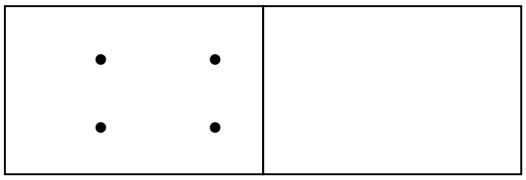

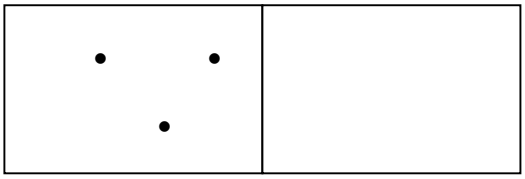

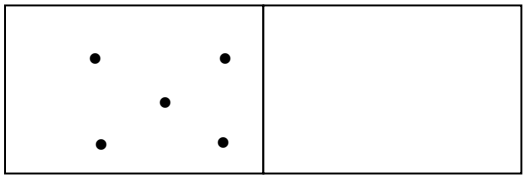

☞ ***Lis le nombre puis continue de dessiner pour compléter les collections :***

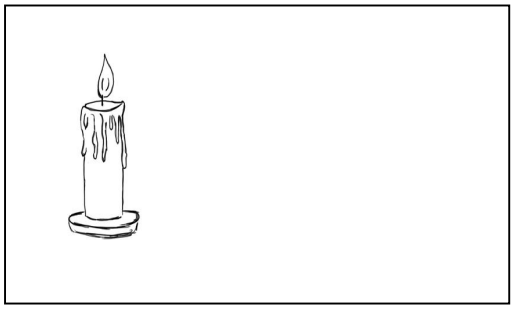

5

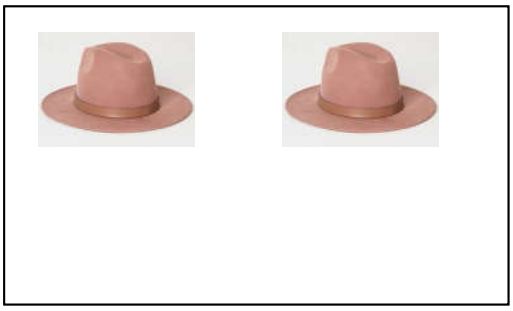

6

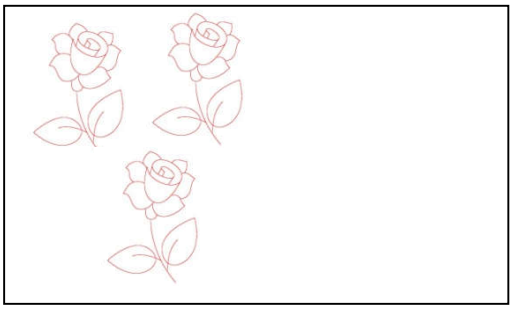

7

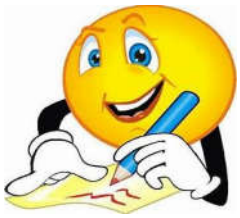